CONTANDO OBJETOS.

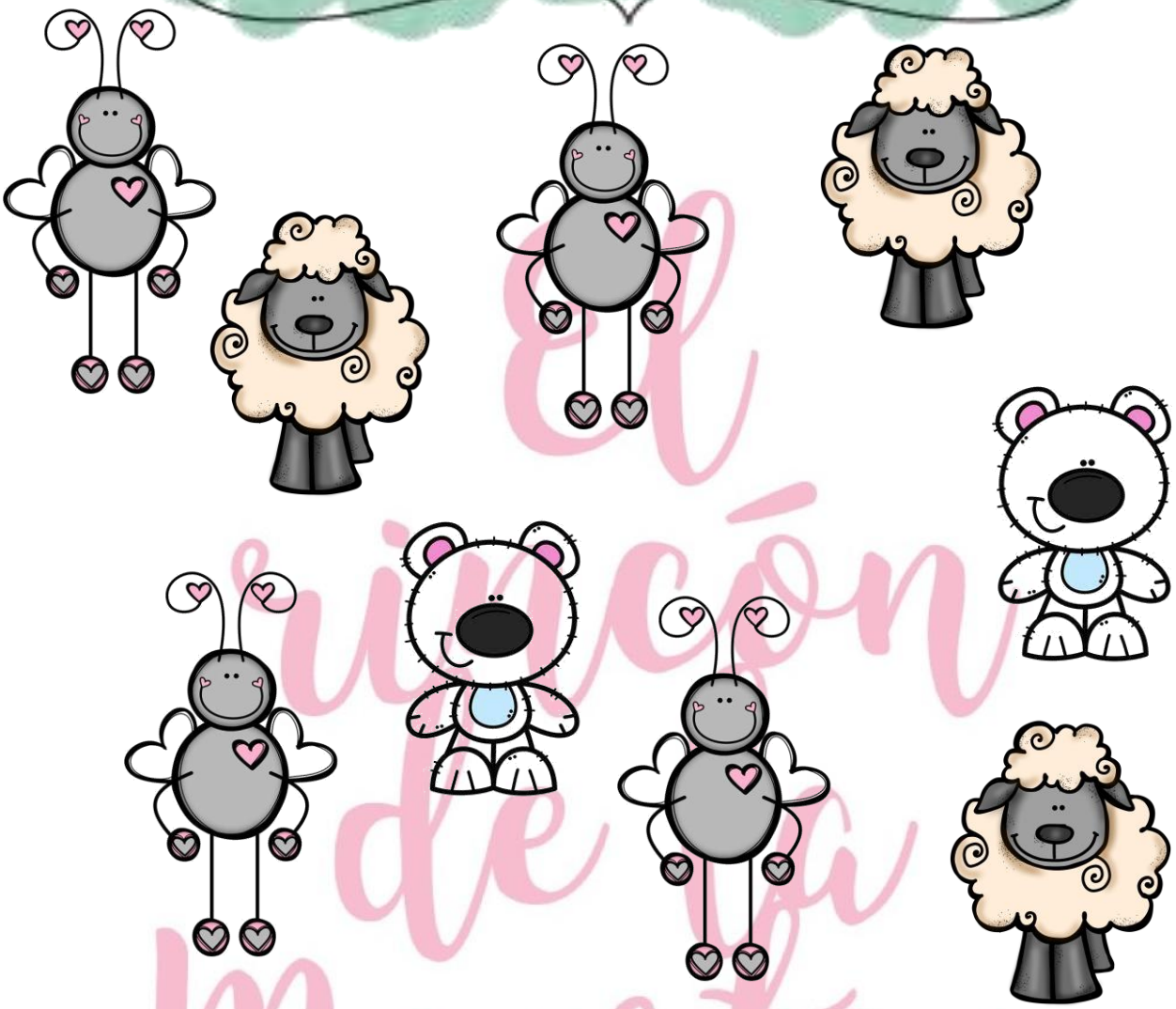

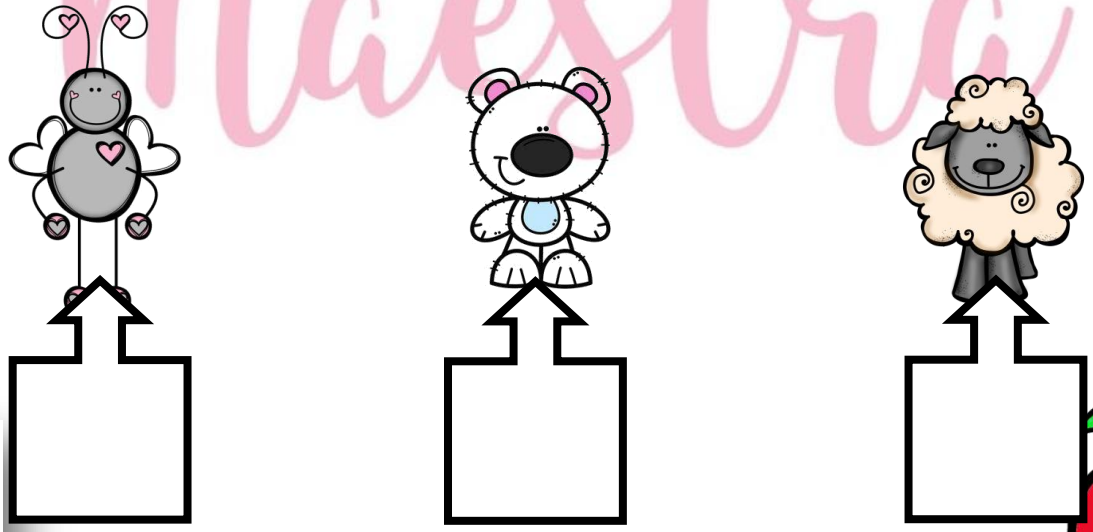

El rincón de la Maestra

INDICA EL NÚMERO CORRECTO.

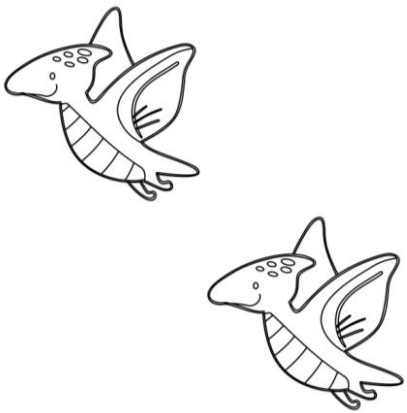

1
5
2

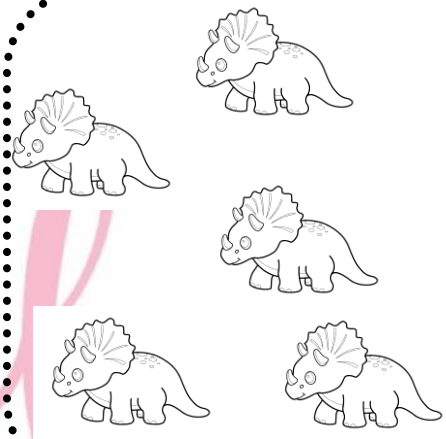

3
4
5

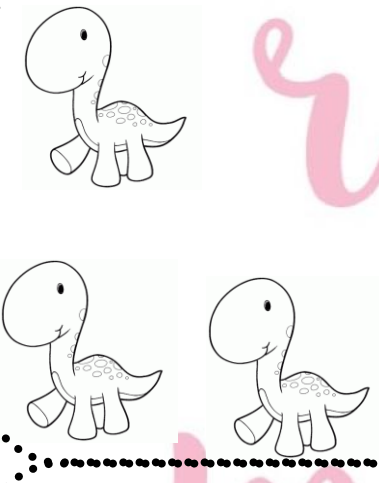

2
3
4

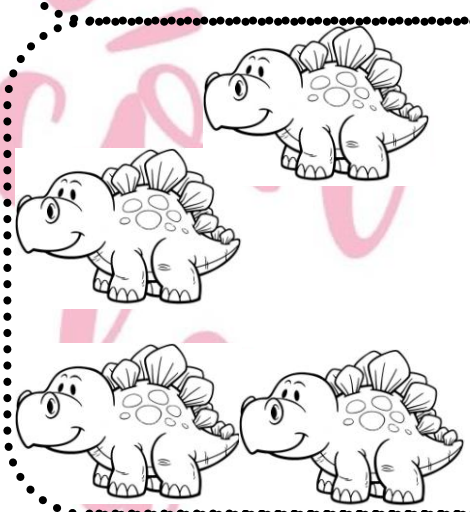

4
5
1

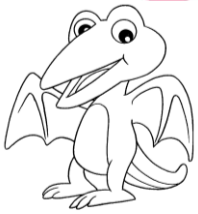

5
1
2

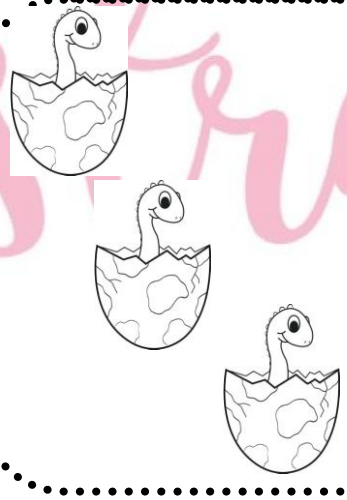

1
4
3

El rincón de la Maestra

El Rincón de la Maestra

UNE LAS CANTIDADES CON SU GRAFÍA.

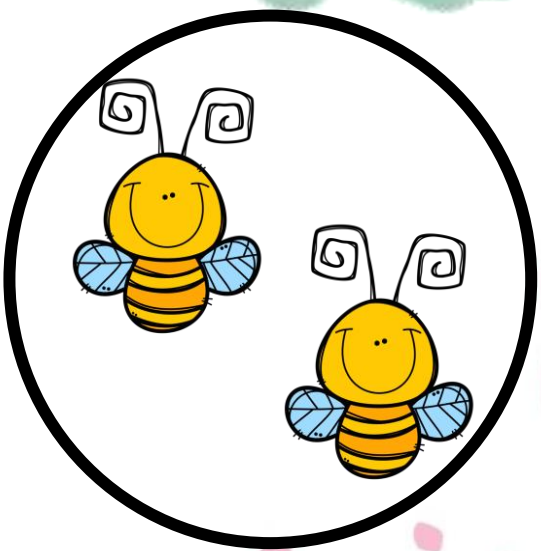

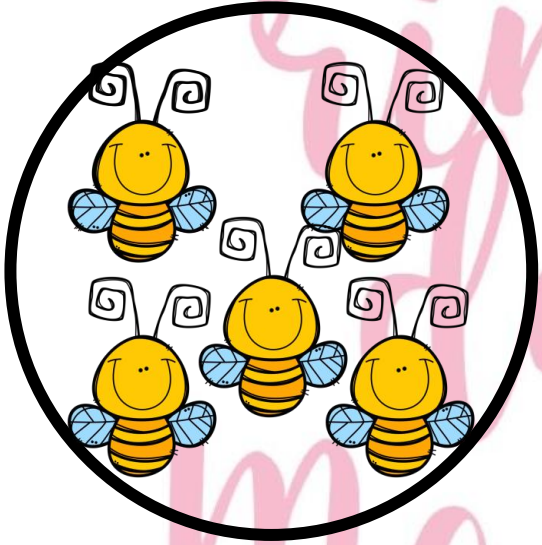

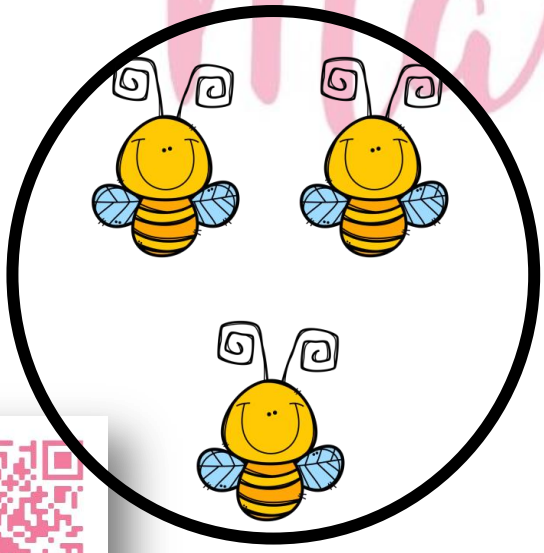

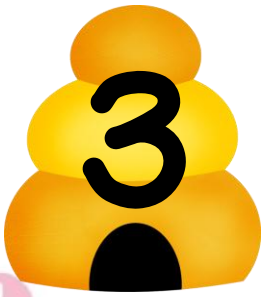

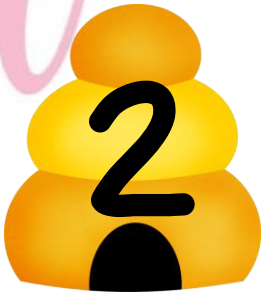

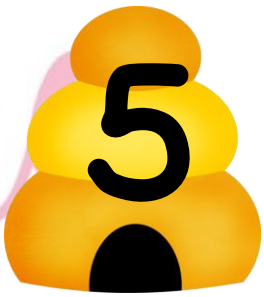

El Rincón de la Maestra

DIBUJA TANTOS PÉTALOS COMO SE INDICA.

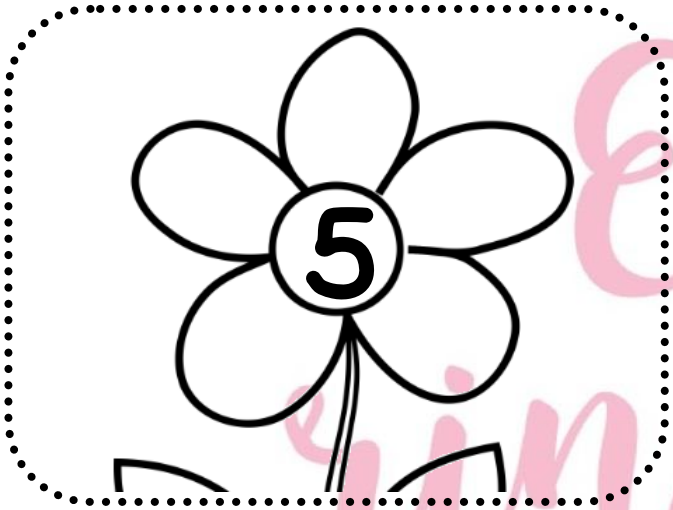

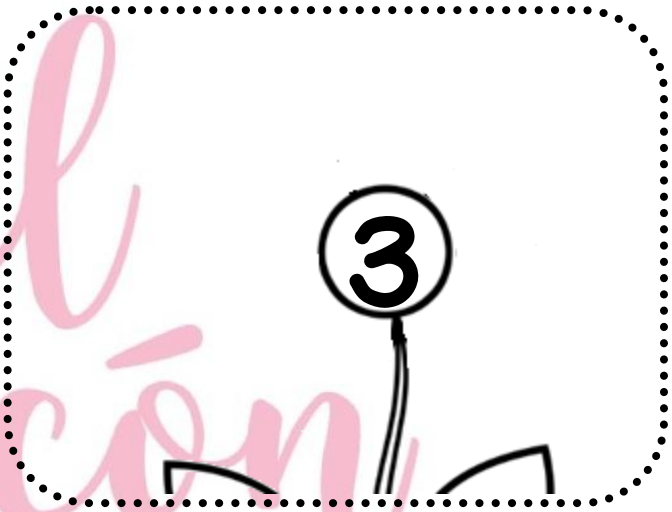

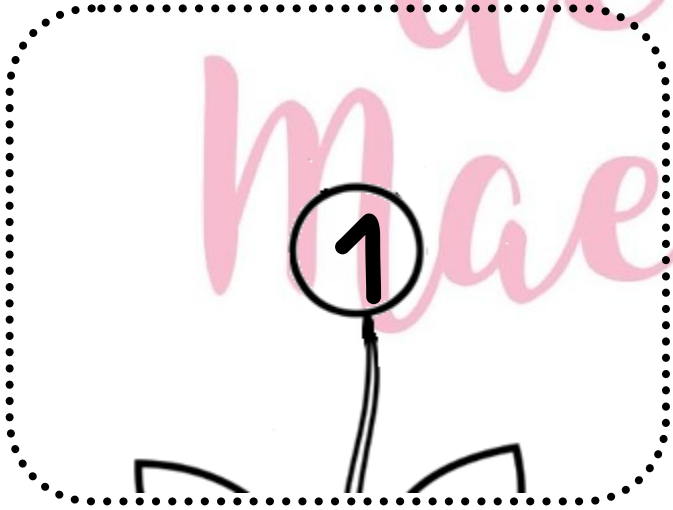

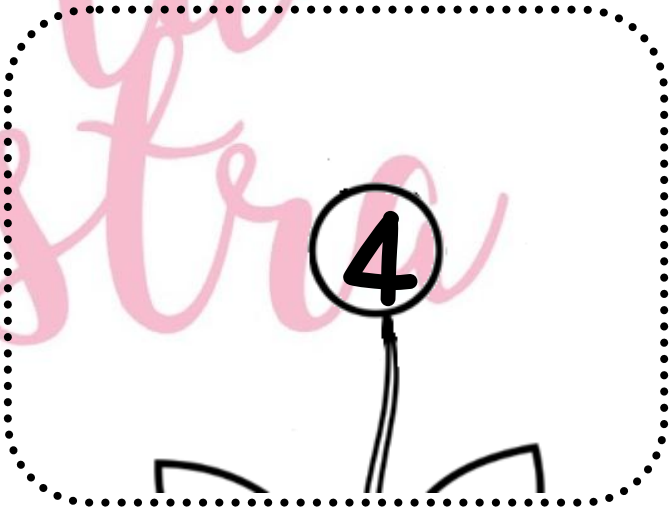

El rincón de la maestra

SUMA.

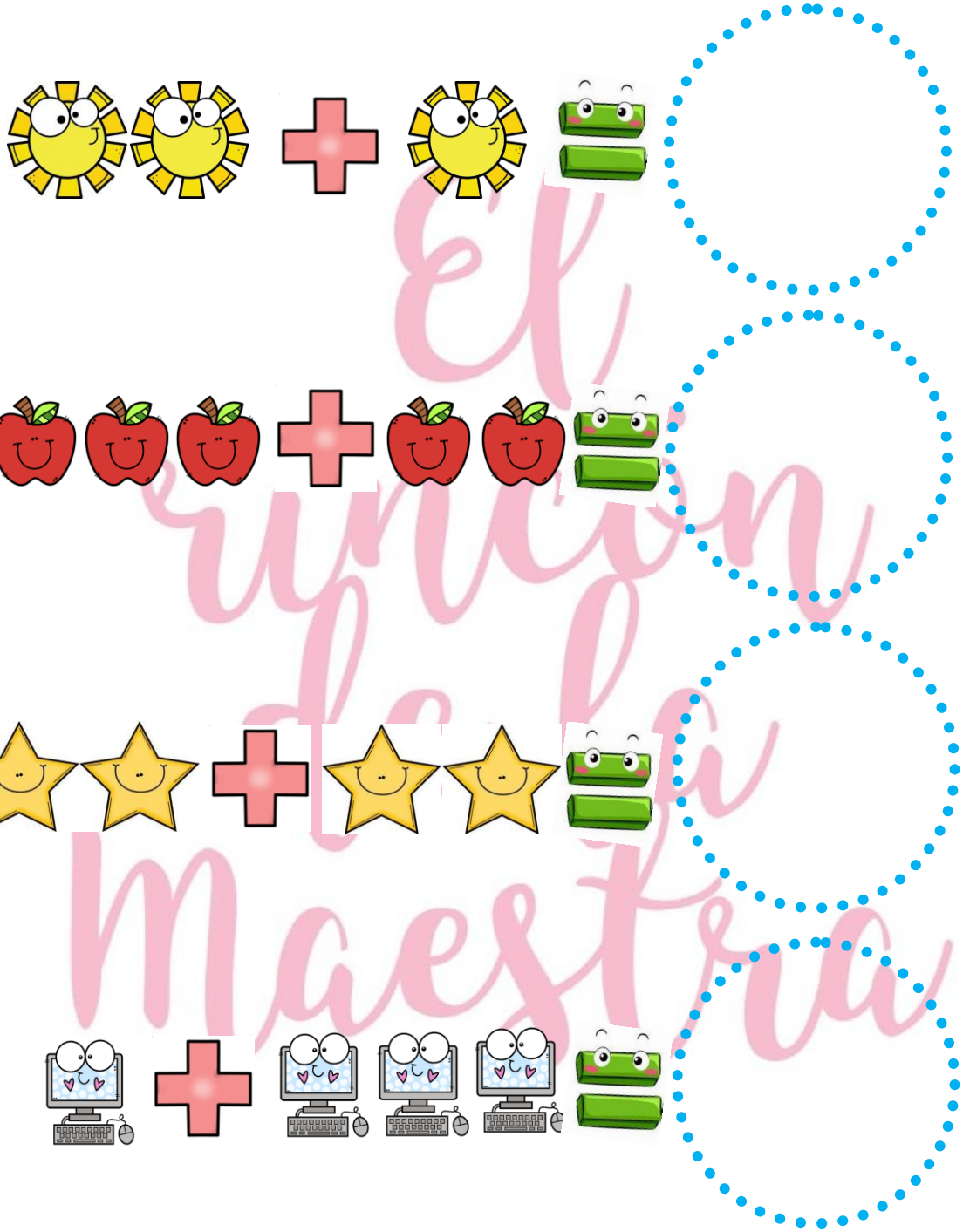

El rincón de la Maestra

DIBUJA TANTOS CIRCULOS COMO INDICA EL NÚMERO.

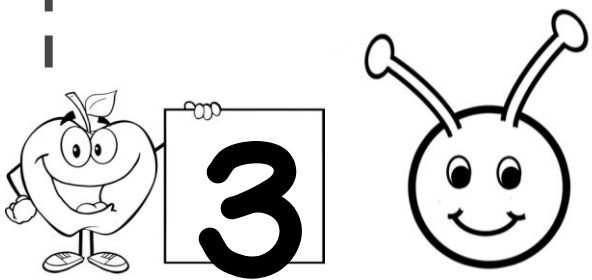

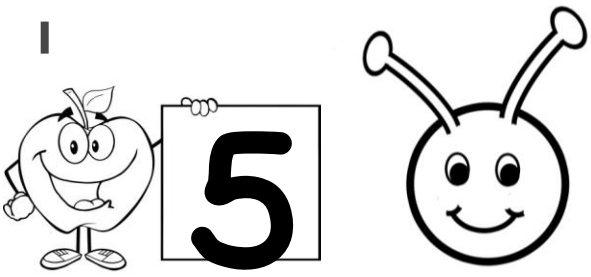

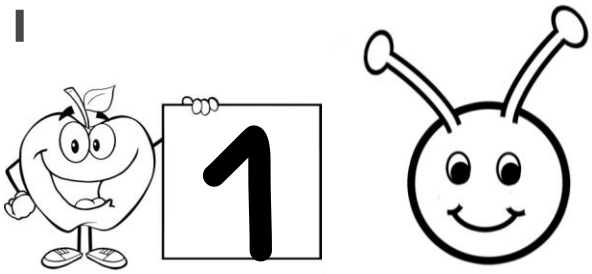

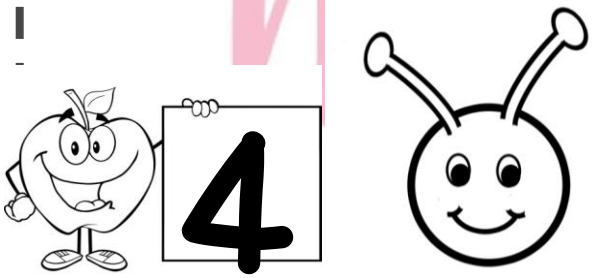

El rincón de la maestra

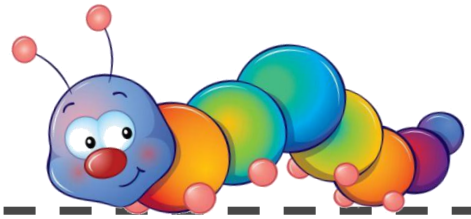

El Rincón de la Maestra blog